Algebra 2 **Name**_____

Section 2.1 p65

11.	**12.**	**13.**

14.

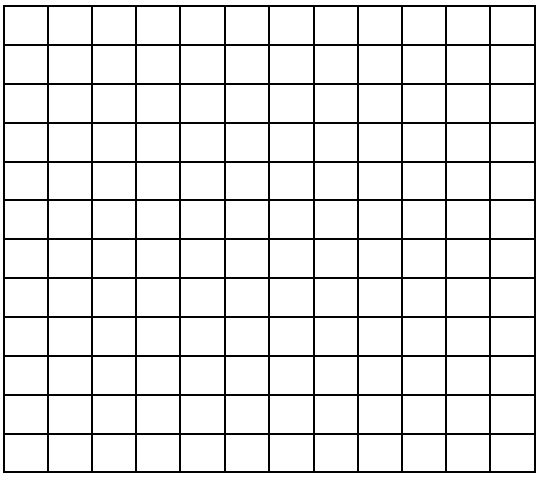

Use your graphing calculator to graph the following equations. Then create a table of values for each equation. Use the domain:{-2, -1, 0, 1, and 2}.

15. 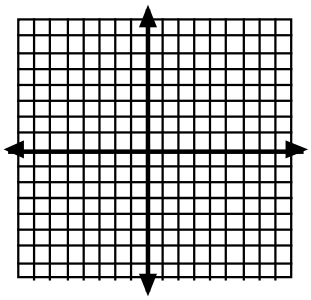	**16.** 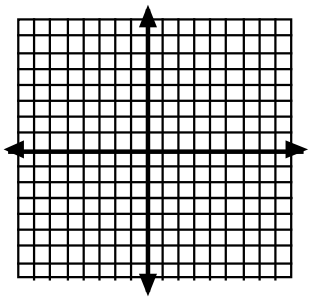	**17.** 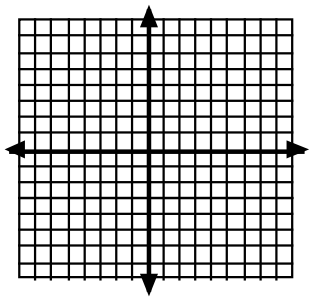
18 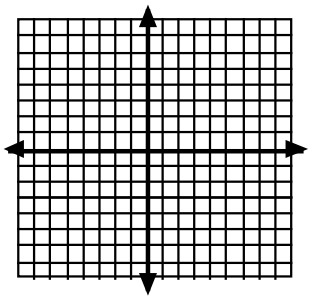	**19.** 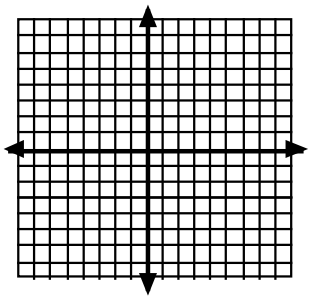	**20.** 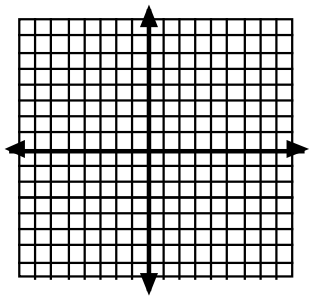

21.	**22.**
23.	
24.	**25.**
26.	**30.**
33.	